Name:_____

CCSS 2.OA.4 Use addition to find the total number of objects arranged in rectangular arrays with up to 5 rows and up to 5 columns….

Repeated Addition Arrays

Directions: Write an equation to solve the problems.

Use repeated addition to write an equation to show how many pumpkins are shown by the array. Circle columns of pumpkins.

Example:

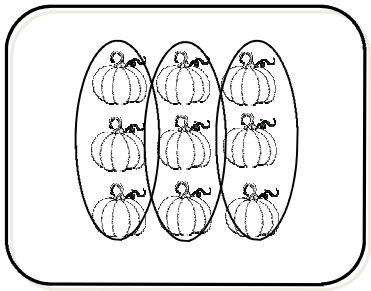

3 + 3 + 3= 9

1.

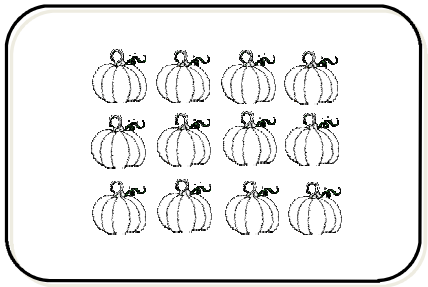

_____

2.

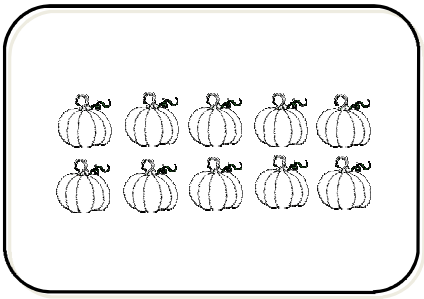

_____

3.

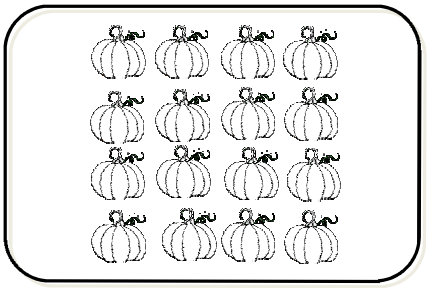

_____

4.

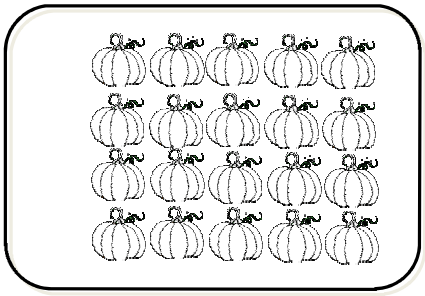

_____

____ I double checked my work.

© www.2ndgradeworksheets.net

Name:_____

CCSS 2.OA.4 Use addition to find the total number of objects arranged in rectangular arrays with up to 5 rows and up to 5 columns….

Repeated Addition Arrays

Directions: Write an equation to solve the problems.

5.

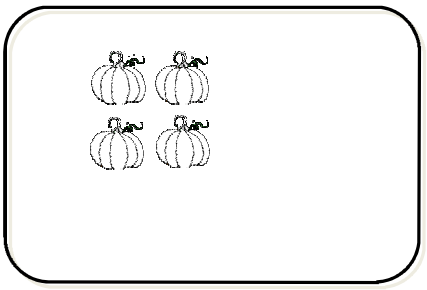

_____

6.

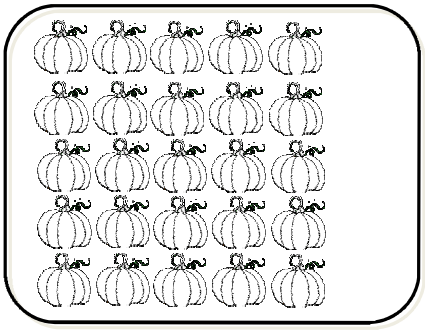

_____

7.

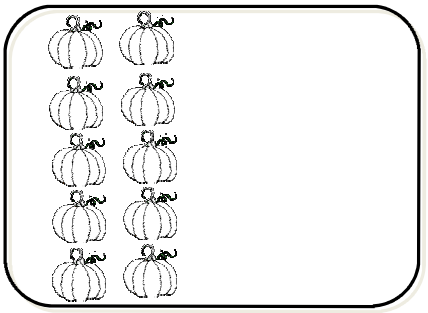

_____

8.

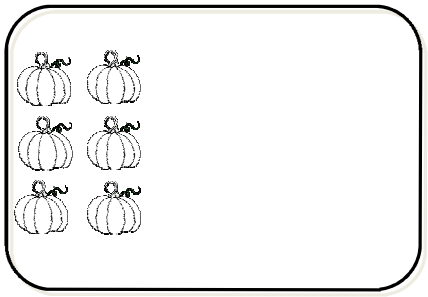

_____

9.

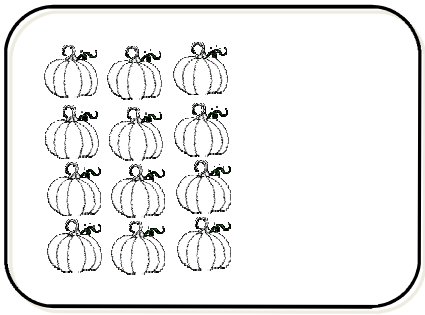

_____

10.

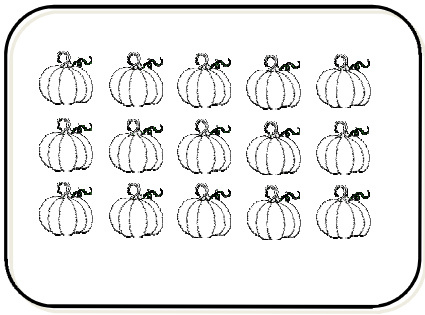

_____

____ I double checked my work.

© www.2ndgradeworksheets.net