Name:_____

CCSS 2.MD.1 Measure the length of an object ……primer

# Measurement

Directions: How many ladybugs long is each object?

1.

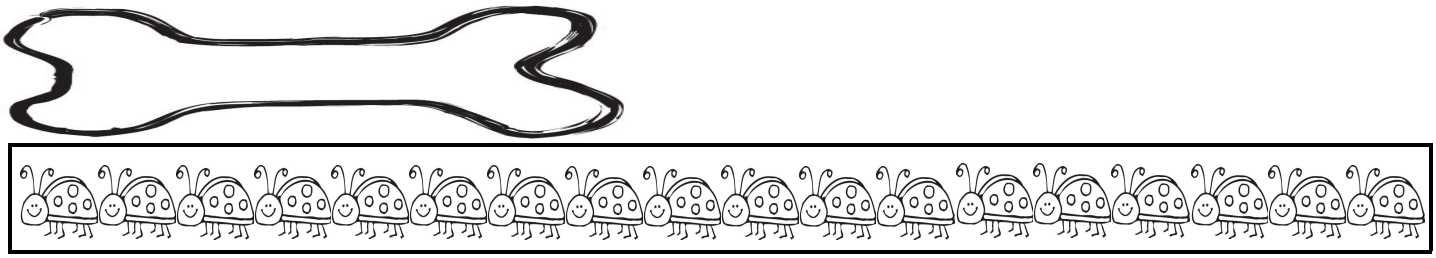

_____ ladybugs long

2.

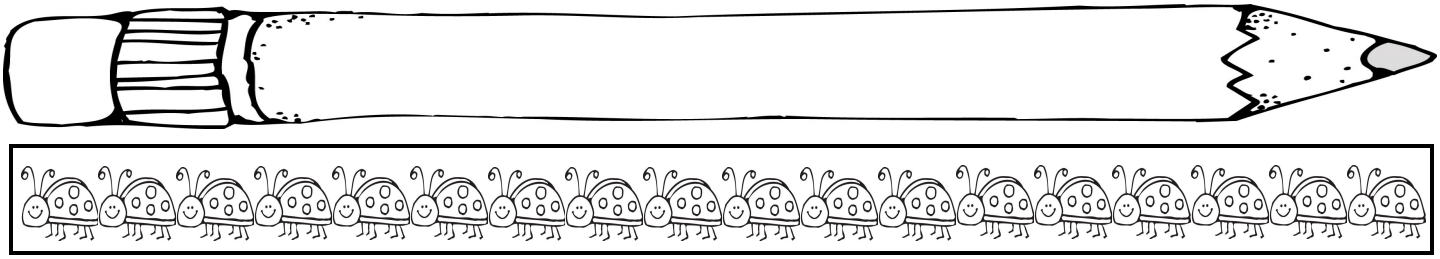

_____ ladybugs long

3.

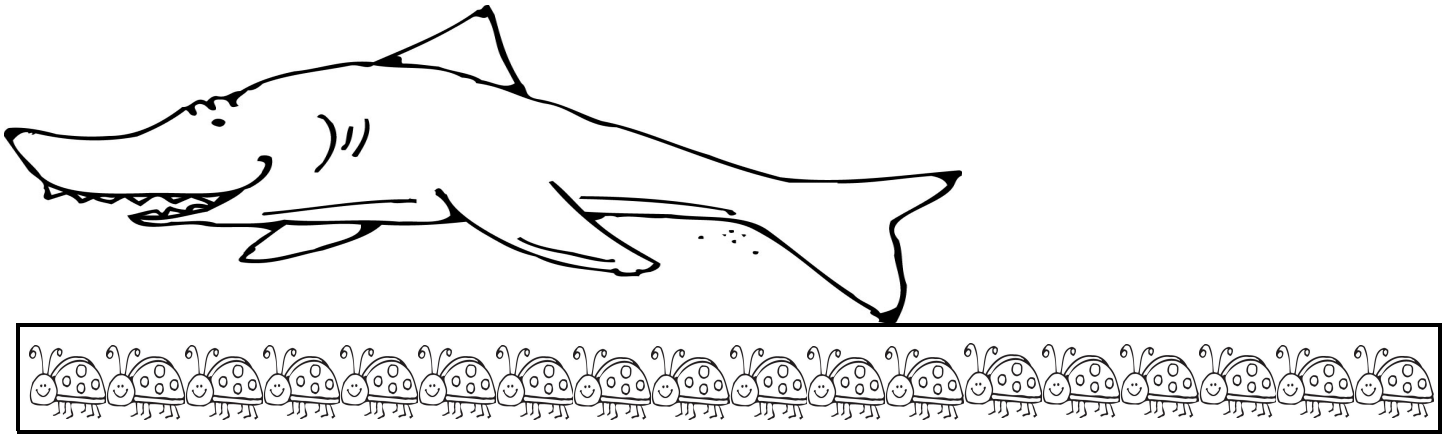

Graphics/fonts copyright DJ Inkers. www.djinkers.com

_____ ladybugs long