Name:_____

CCSS 2.NBT.3 Read and write numbers to 1000 using base-ten numerals, number names, and expanded form.

Place Value Blocks

Directions: Write the number shown by the blocks using digits.

1.

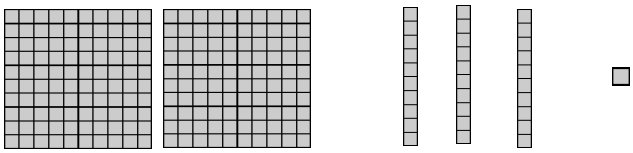

_____

2.

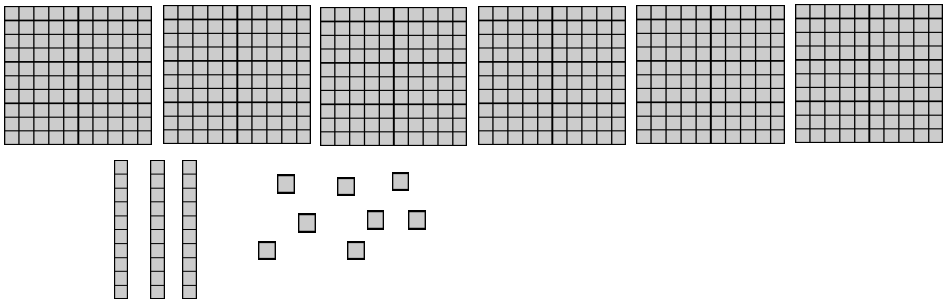

_____

3.

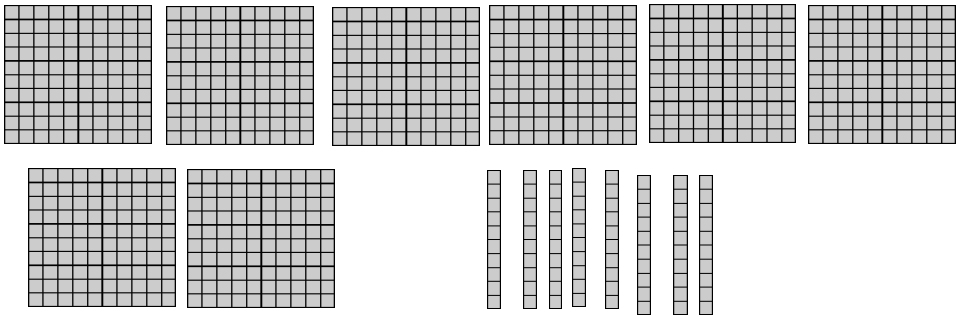

_____

4.

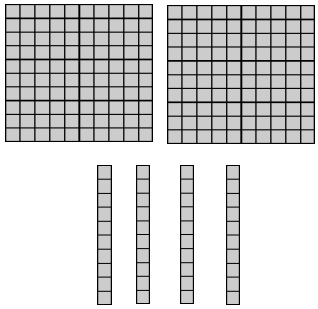

_____

____ I double checked my work.

© www.2ndgradeworksheets.net

Name:_____

CCSS 2.NBT.3 Read and write numbers to 1000 using base-ten numerals, number names, and expanded form.

Place Value Blocks

Directions: Write the number shown by the blocks using digits.

5.

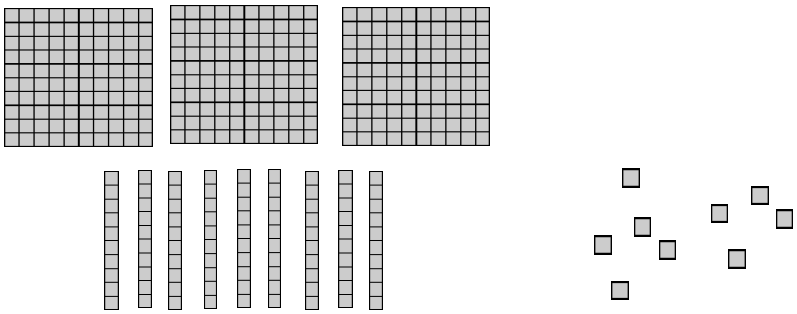

_____

6.

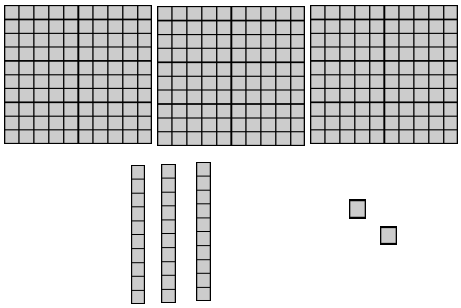

_____

7.

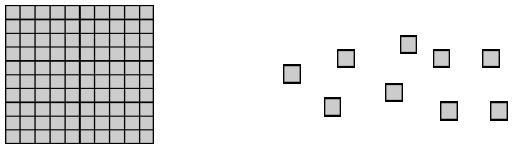

_____

8.

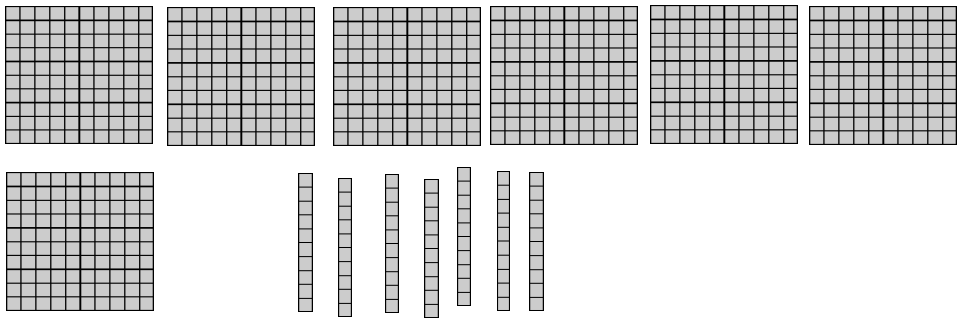

_____

____ I double checked my work.

© www.2ndgradeworksheets.net